Name

Date

Counting Cats and Dogs

AN ADDITION GAME

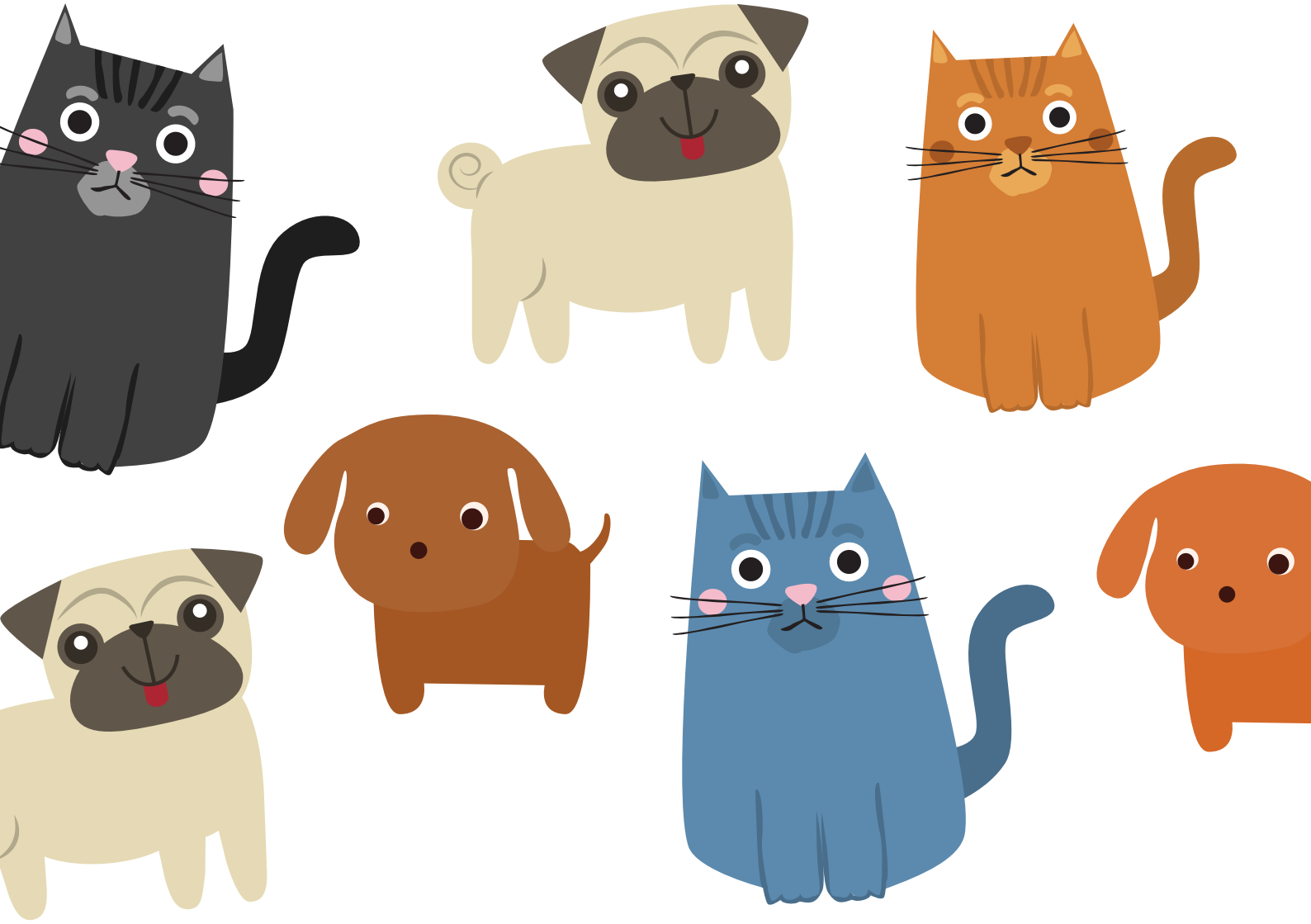

Directions: Count how many of each animal you see. Write the answers at the box provided below.

Cats:

Dogs: